Big Maths Repeat Questions

Step 4 Fractions of a Whole

I can spot a quarter

Remember To:

- look for one of four equal pieces
- first find a half of the shape
- check that the quarter is equal in size to half of a half

Shade One Quarter If the Shape Has Equal Pieces

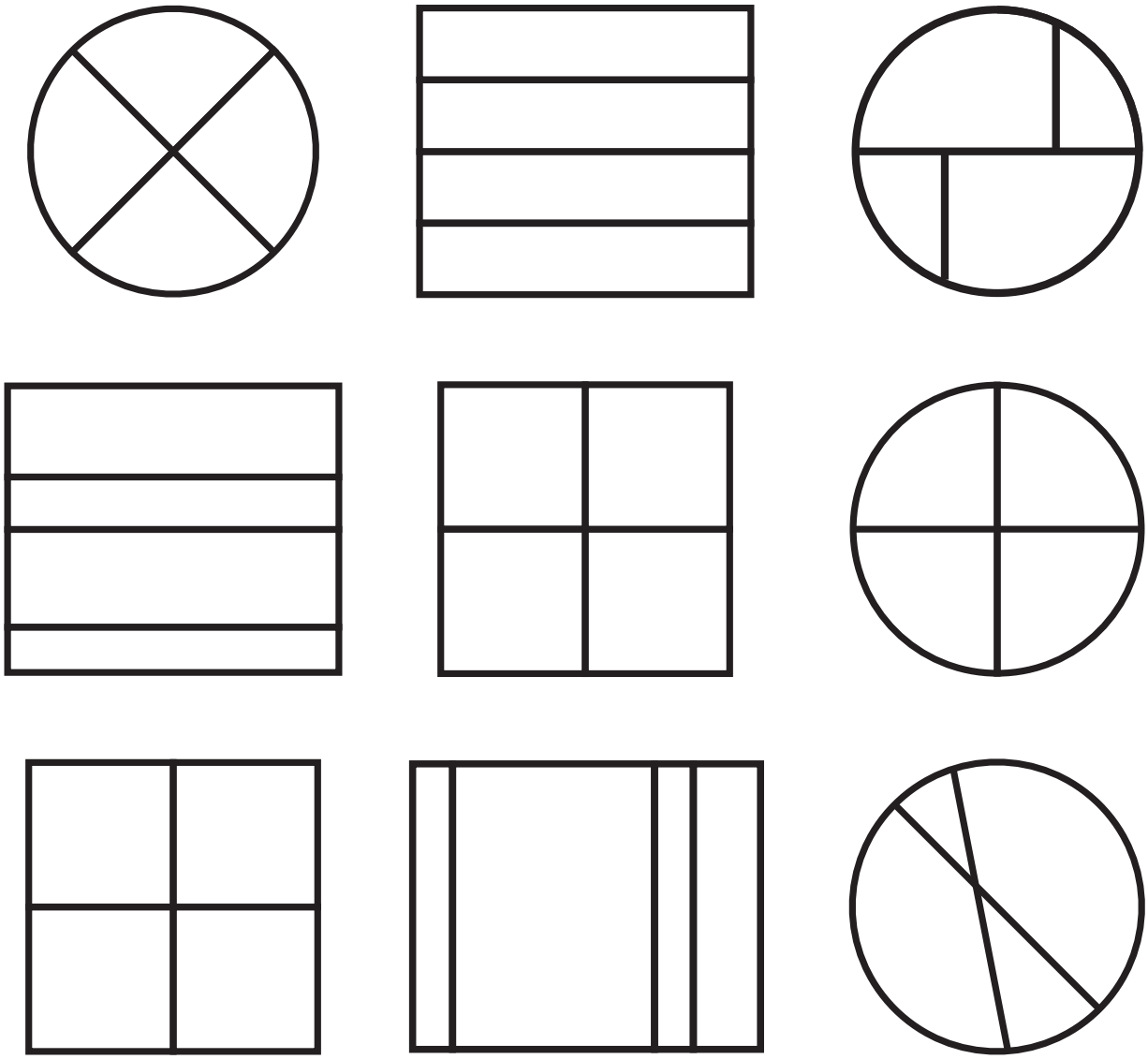

Big Maths Repeat Answers

Step 4 Fractions of a Whole

I can spot a quarter

Remember To:

- look for one of four equal pieces
- first find a half of the shape
- check that the quarter is equal in size to half of a half

Shade One Quarter If the Shape Has Equal Pieces

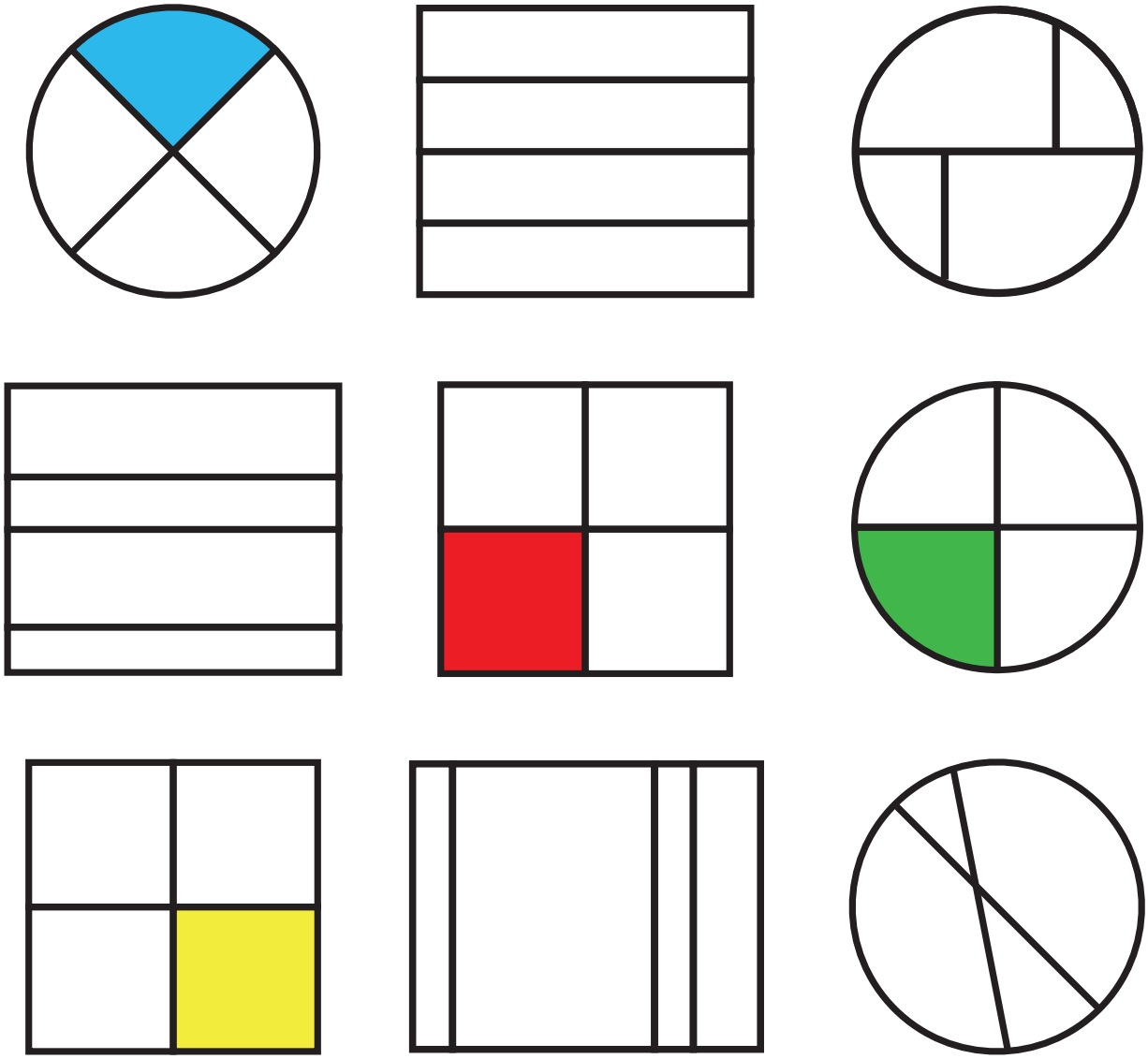

Other answers are possible