Big Maths Repeat Questions

Step 2 — **Fractions of a Whole**

I can spot a half

Remember To:

- check that the two pieces are equal size
- shade one half

Tick the Shapes With One Half Shaded

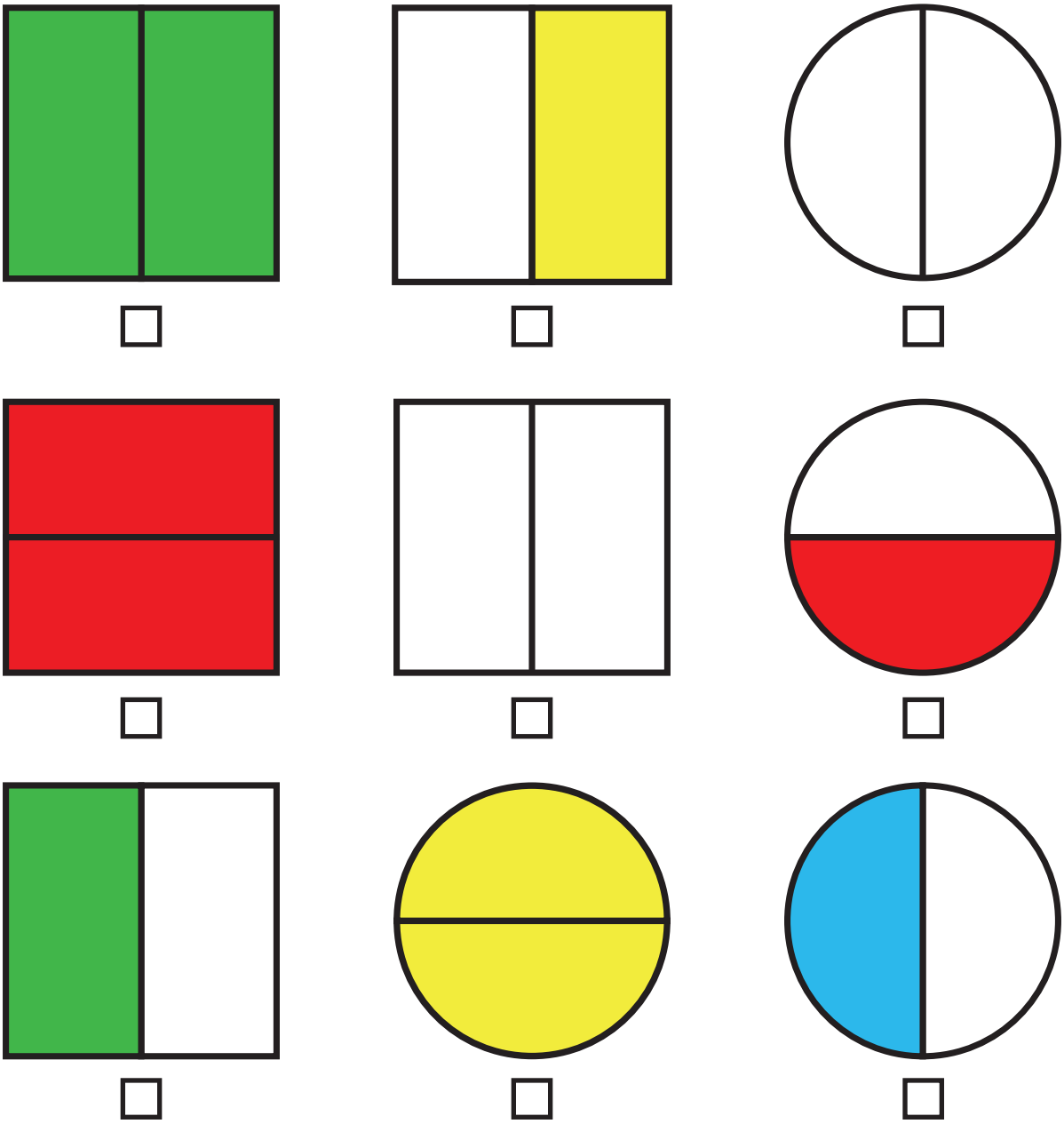

Big Maths Repeat Answers

Step 2 Fractions of a Whole

I can spot a half

Remember To:

- check that the two pieces are equal size
- shade one half

Tick the Shapes With One Half Shaded

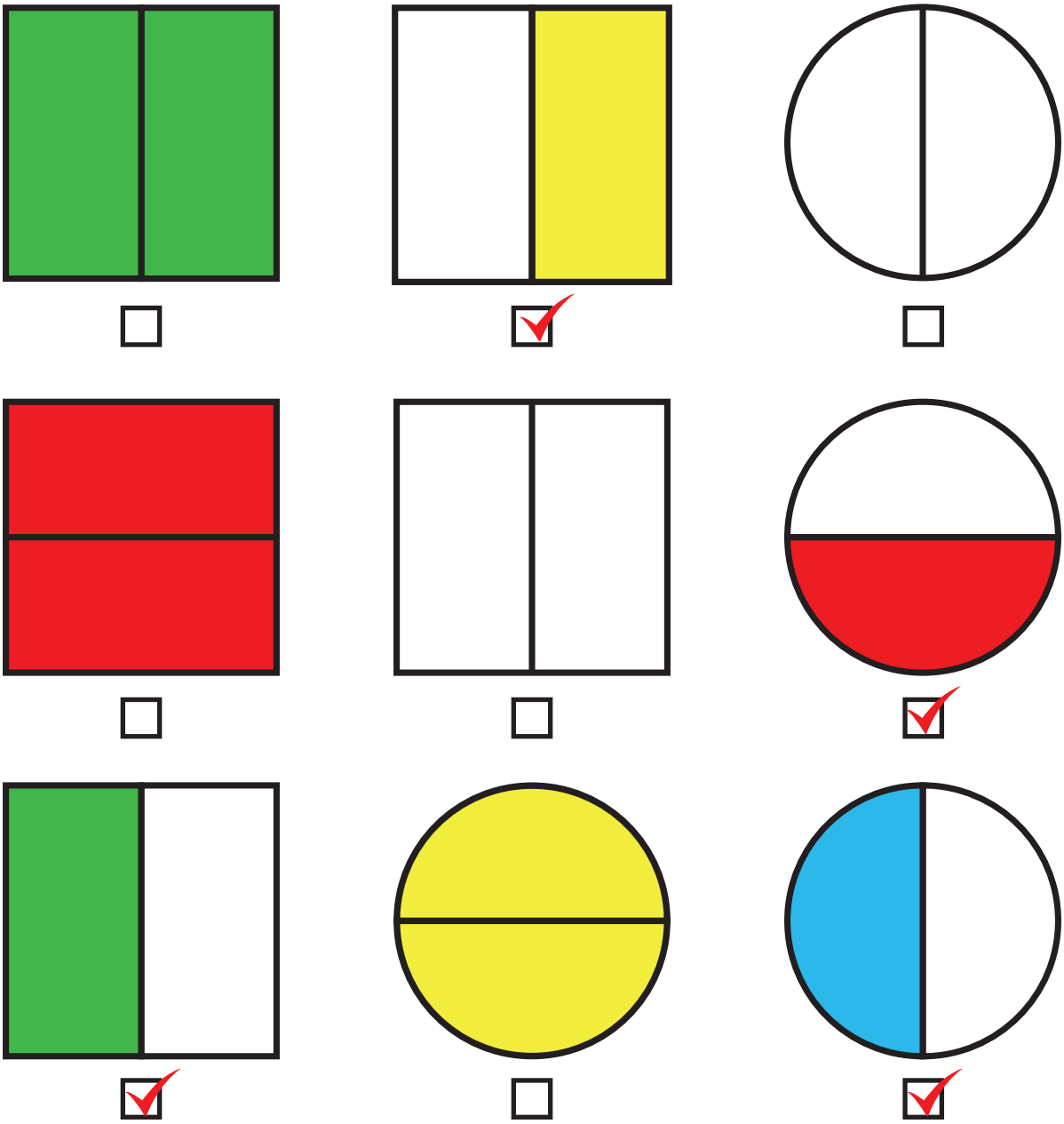