3D Shape Properties

Name _____

Match the shape to the name.

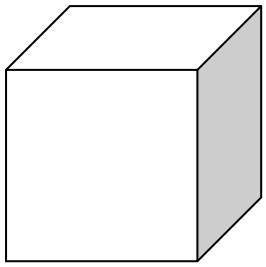	**Sphere**
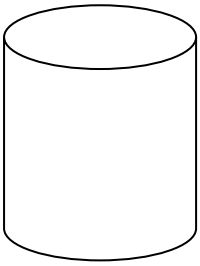	**Cube**
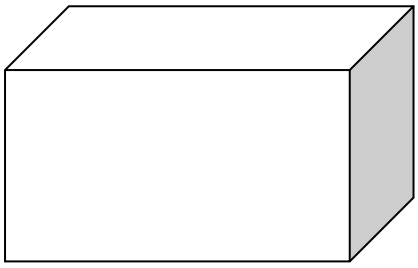	**Cone**
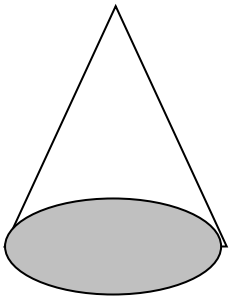	**Cylinder**
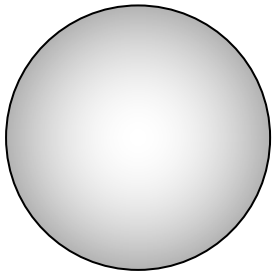	**Cuboid**

Cube Cylinder Cuboid Cone Sphere